HOLIDAYS' HOMEWORK

SUBJECT	HOMEWORK
ENGLISH	**BEEHIVE :** **Q1** Margie witnessed a very different sort of school in the chapter '**THE FUN THEY HAD'**. Due to pandemic (COVID-19) you are also experiencing a different type of schooling through Online classes. Compare the three types (as per the chapter, physical classes and online classes) of schooling and write the comparison in about 100 words **(to be done in Literature notebook/ register)**. **MOMENTS :** **Q2 THE LOST CHILD:** I went to Trade fair with my friends on 15th November. We all were happy and excited. Suddenly..... Complete the story in your own words. Relate your story to the theme of the story. **(200 words) (to be done in Literature notebook/ register)** **BRAVIA :** **Q3** Do **Worksheet No. 1 to Worksheet No. 10** of COMPREHENSIONS in English Bravia **(Page No. 7 to 26)**. **Q4** Do **Worksheet No. 77 and Worksheet No. 78** of SENTENCE REORDERING in English Bravia **(Page No. 227 to 230)**. **Q5** Prepare a detailed Report on any one English poet given below by adding his writings, his style and any other prominent feature followed by him while writing. **Attempt on any sheet(s) available at home.** **(a)** Robert Frost **(b)** Subramania Bharti **(c)** William Wordsworth **SUBJECT ENRICHMENT ACTIVITY (SPEAKING SKILL):** Students are guided to prepare **any one** topic from the following for speaking skill. **(Time limit 2 to 3 minutes)** **1)** Future of English in India **2)** Value of Discipline in Your Life **3)** Are we Happy? **4)** Participation of Students in Politics **5)** Importance of Vocational Education **6)** A World free from War **7)** The Impact of Privatization **8)** India as a World Power **9)** India's Relations with the Neighbouring Countries **10)** Advantages and Disadvantages of Hostel Life
HINDI	**प्रश्न–1** अप्रैल और मई में करवाया गया पाठ्यक्रम याद कीजिए। **प्रश्न–2 निम्न अभ्यास कार्य व्याकरण की पुस्तक (व्याकरण प्रवाह) में कीजिए :** **(1)** उपसर्ग (पृष्ठ संख्या 50, 51, 52) **(2)** प्रत्यय (पृष्ठ संख्या 62, 63) **प्रश्न–3 निम्न अभ्यास कार्य व्याकरण की उत्तर पुस्तिका में कीजिए :** अपठित गद्यांश 1–11 (पृष्ठ संख्या 19–23) **प्रश्न–4 वाचन कौशल के अंतर्गत निम्न में से किसी एक विषय पर भाषण याद कीजिए। (समय सीमा 2–3 मिनट)** **(1)** श्रम से ही राष्ट्र का कल्याण **(3)** नारी सशक्तिकरण **(5)** विद्यार्थी जीवन और अनुशासन **(2)** गंगा–हमारी सांस्कृतिक गरिमा **(4)** विज्ञान और मानवता का भविष्य **प्रश्न–5 'हमारा भोजन और स्वास्थ्य'** विषय पर पोस्टर बनाइए। **(घर पर उपलब्ध किसी भी शीट पर बनाइए)**
MATHS	**Q1** Complete Chapter-2 (Polynomials) full and Chapter-1 (Number Systems) (Exercise - 1.1) in fair register. **Q2** Do all examples of Chapter-2 and Exercise - 1.1 in fair register.

Contd……..

Q3 Learn and write the following on any sheet(s) available at your home:

(a) IDENTITIES used in Chapter-2 **(b)** TABLES (2 to 25, 1/2, 1.5 and 2.5) **(c)** SQUARES (2-30)

Q4 Define the following NUMBERS with examples : (to be done in fair notebook/ register)

(a) Natural Numbers **(e)** Irrational Numbers

(b) Whole Numbers **(f)** Real Numbers

(c) Integers **(g)** Prime Numbers

(d) Rational Numbers **(h)** Composite Numbers

Q5 **SUBJECT ENRICHMENT ACTIVITY (SEA) :** Read thoroughly Chapter -3 (Coordinate Geometry). Prepare a project on **any sheet(s)** available at your home and elaborate the following points with examples:

(a) Cartesian plane and coordinate Axis **(d)** Abscissa and Ordinate

(b) Quadrant **(e)** Plotting a point in the plane if its Coordinates are given

(c) Origin

SCIENCE

NOTE: Question No. 1 to Question No. 4 are to be done in fair notebook/ register of Chemistry.

Q1 Complete all the **NCERT** Exercises of Chapter-1 (Matter in Our Surroundings).

Q2 Give Reasons :

a) Spreading of smell of cake being baked throughout the house.

b) People sprinkle water on the roof after a hot sunny day.

c) Doctors advise to put strips of wet cloth on the forehead of a person having high fever.

d) Temperature of a substance remain constant during its melting or boiling point.

e) Cotton is solid but it floats on water.

Q3 Answer the following :

a) Why does Evaporation causes cooling?

b) Why does the rate of evaporation of an aqueous solution decrease with increase in humidity?

c) Why do we feel comfortable under a fan when we are perspiring?

d) 'A small volume of water in a kettle can fill a kitchen with steam'. Explain.

e) Why does Sugar crystals dissolve faster in hot water than cold water?

Q4.

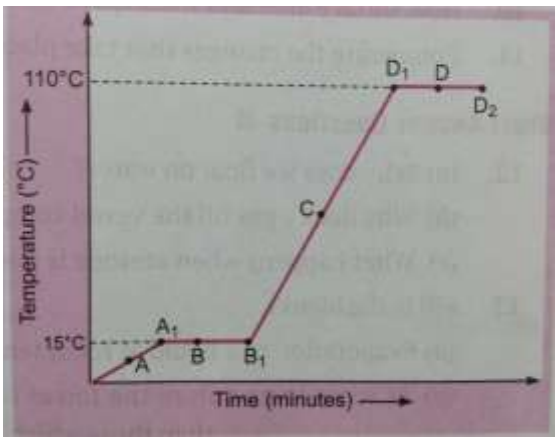

The temperature time graph given above shows the heating curve of a Pure WAX. From the graph answer the following questions :

a) What is the physical state of the substance at the points A, B, C and D?

Contd……..

b) What is the melting point of the substance?

c) What is the boiling point of the substance?

d) Which portions of the graph indicates that change of state is taking place?

e) Name the terms used for the heat absorbed during the change of states involved in above process.

Q5 SUBJECT ENRICHMENT ACTIVITY (SEA) :

Read Chapter - 15 (Natural Resources) thoroughly and Prepare a project on sheet(s) available at your home.

SOCIAL SCIENCE

Q1 Revise the following:

- ✓ **History** : Chapter: 1 (The French Revolution)
- ✓ **Geography** : Chapter: 1 (India: Size and Location)
- ✓ **Political Science** : Chapter: 1 (What is Democracy? Why Democracy?)
- ✓ **Economics** : Chapter: 2 (People as Resource)

Q2 These days it is heard in the news that river Ganga has become very clean.

How has this become possible? Find out the possible reasons and write in about 100 words.

Also find out the **COURSE** of river Ganga and prepare a **FLOW CHART**. **(to be done in fair notebook/ register of Geography)**

Q3 Prepare MIND MAPS for Chapter-1 (The French Revolution) of History. The following Topics are to be covered:

(to be done in fair notebook/ register of History)

(a) French Society During the Late Eighteenth Century

(b) The Outbreak of the Revolution

(c) France Abolishes Monarchy and Becomes a Republic

(d) The Abolition of Slavery

(e) The Revolution and Everyday Life

Q4 Write in detail about the following personalities : (to be done in fair notebook/ register of History)

(a) MAHARAJA HEMCHANDRA VIKRAMADITYA

(b) LACHIT BORPHUKAN

(c) RANA HAMMIR SINGH

(d) RAMPYARI GURJAR AND HARVEER SINGH GULIA

(e) MAHARAJA SUHELDEV

(f) RANI NAIKI DEVI:THE GUJARATI QUEEN FROM GOA

(g) CHHATRAPATI SHIVA JI

Q5 SUBJECT ENRICHMENT ACTIVITY : Prepare a Project on the following topic :

DISASTER MANAGEMENT

NOTE: 1) The Project should be handwritten by students themselves. The Project should not exceed more than ten pages.

2) Prepare the PROJECT on any sheet(s) available at your home.

INFORMATION TECHNOLOGY

NOTE: Attempt both the questions in your fair notebook/ register.

ANSWER THE FOLLOWING QUESTIONS:

Q1 Your school has a document enlisting names of school students who have passed this year and taken admissions in further courses.

Write the different options to edit the document for the following changes:

a) The name Shilpy has been misspelled as Shilpey in several places in the text. _____

b) The word college as it occurs in the text should be capitalized. _____

c) Find the word defiant and replace it with the word aggressive. _____

d) Save the file. _____

Contd……..

Q2

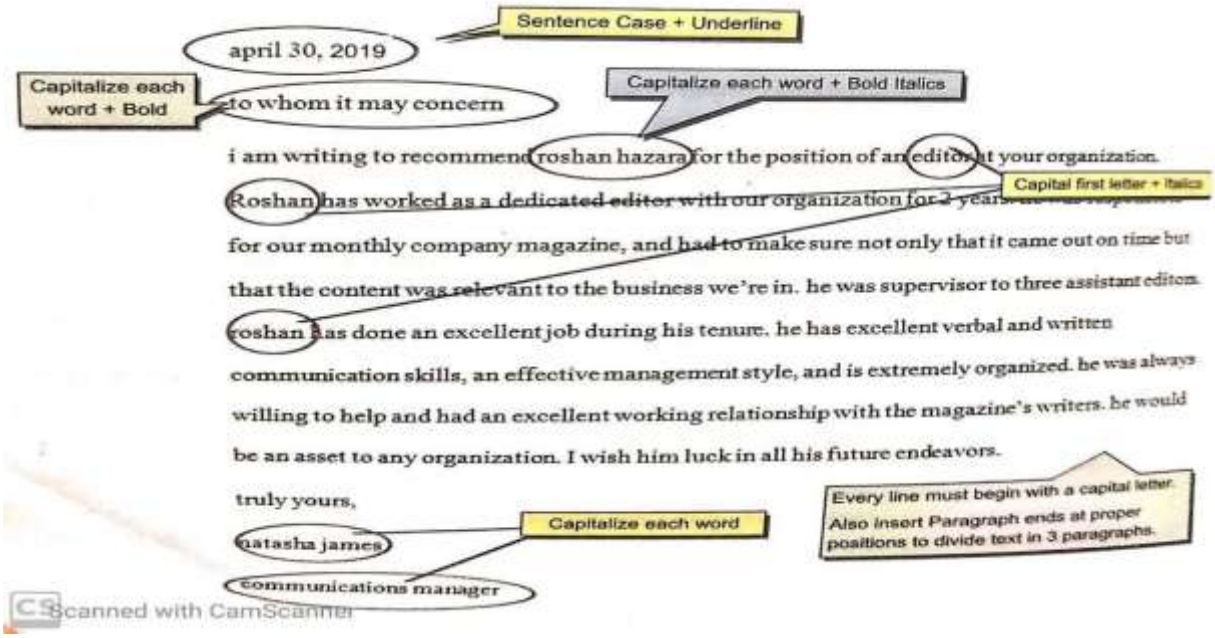

A manager asked his company typist, who is a fresher, to type a letter for him. He typed the letter correctly but he typed everything in small letters. Help him format the letter as per following specifications shown in colored boxes.

Prepare the formatted letter as output.

ART & CRAFT

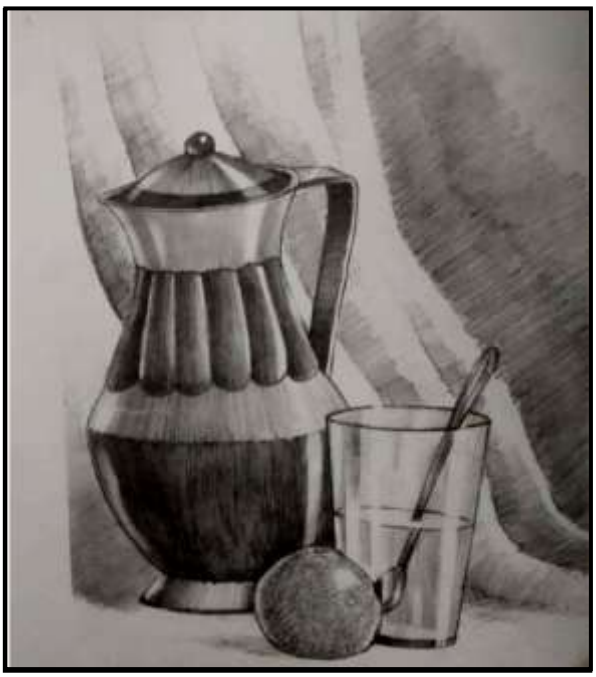

Q **Observe the given pictures carefully and DRAW the same pictures on any sheet(s) available at your home.**

(a)

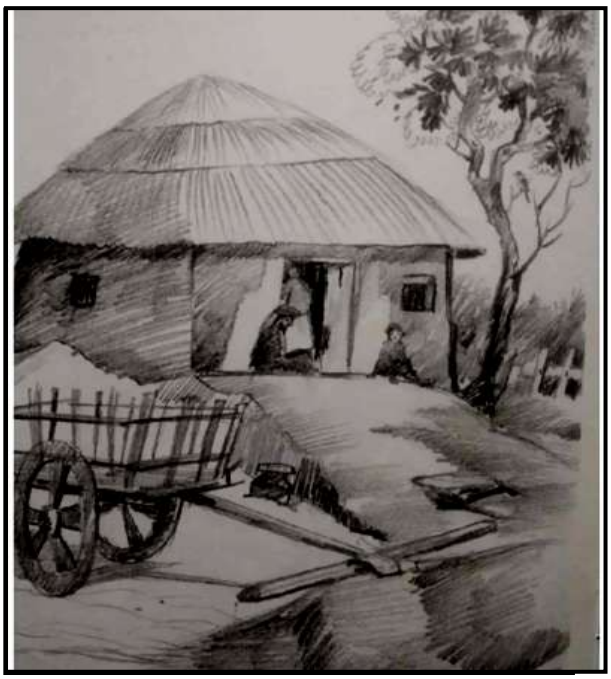

Still Life

(b) A Village Scene

IMPORTANT FOR PARENTS TO NOTE

- **Parents are not to do the homework on behalf of their ward.**
- **The work done by your ward shall be graded.**
- **If the teacher feels that the work has been done by the parents, it shall be disqualified.**